Decimal Grids

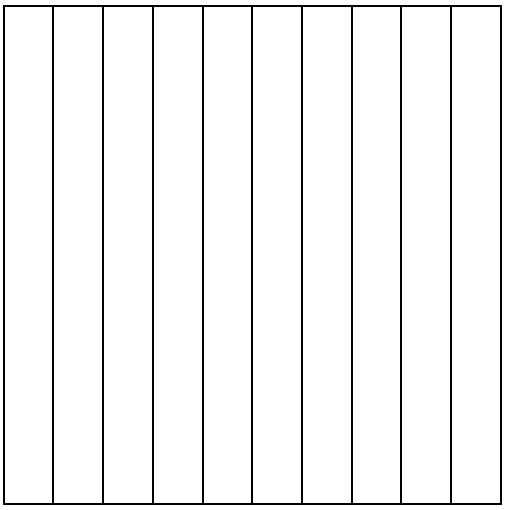

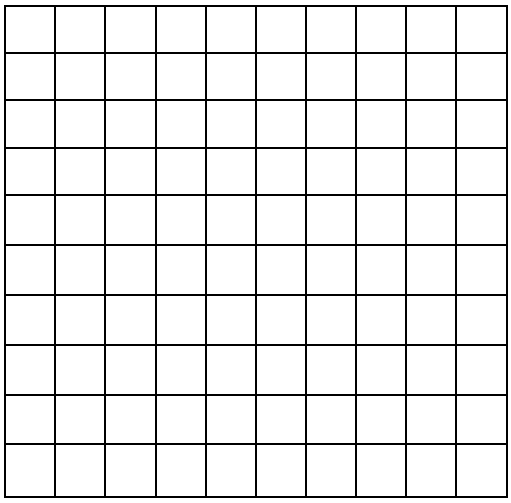

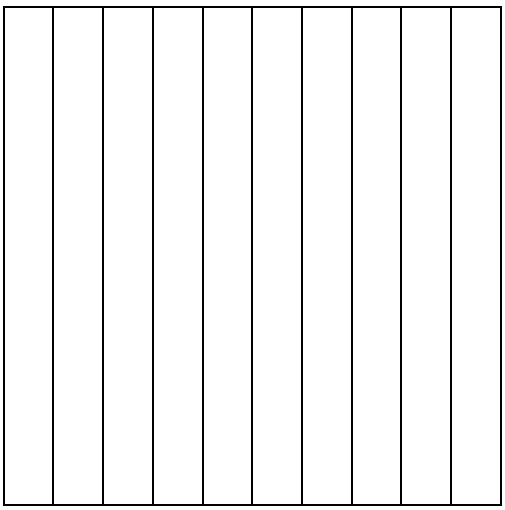

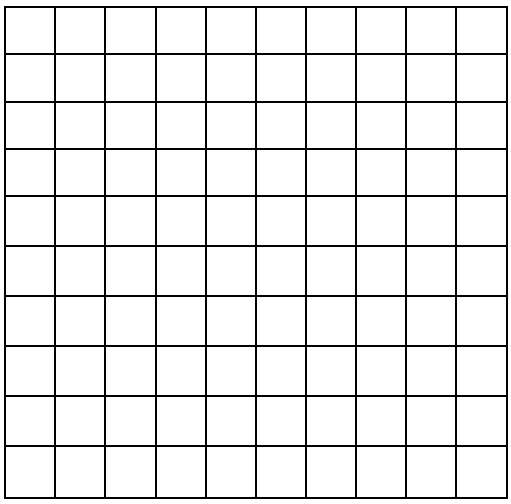

Show the following decimals on the square grids above:

a) 0.4 b) 0.60 c) 0.8 d) 0.70

Use the above square grids to show the equivalence of the following decimals:

e) 0.5 = 0.50 f) 0.90 = 0.9 g) 0.2 = 0.20 h) 0.40 = 0.4